St James' Primary School
MUSWELLBROOK

Skellatar Stock Route MUSWELLBROOK NSW 2333
P (02) 6543 3094 E admin@muswellbrook.catholic.edu.au ABN 79 469 343 054

KG - MRS SMITH

LEARNING FROM HOME

MONDAY 30 AUGUST TO FRIDAY 3 SEPTEMBER

NOTE – You are asked to do these worksheets in conjunction with the SJM Home Learning site (http://www.sjmhomelearning.weebly.com)

Name: _____

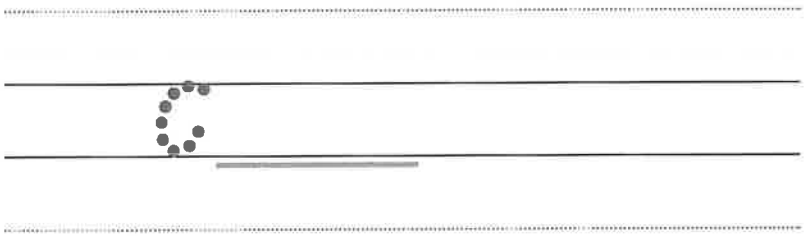

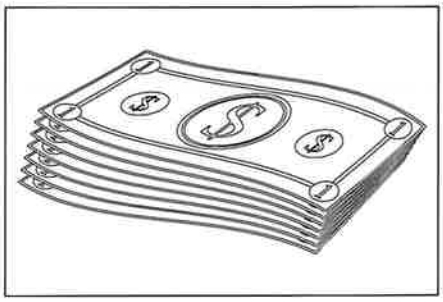

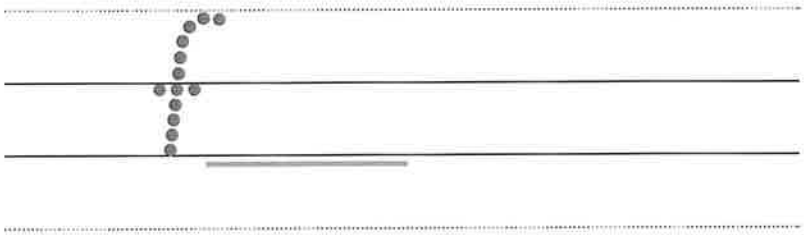

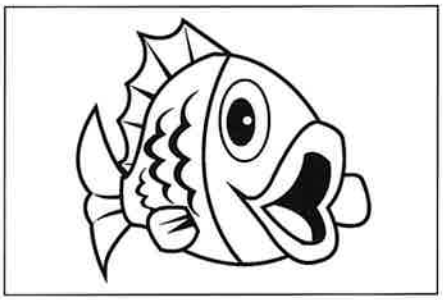

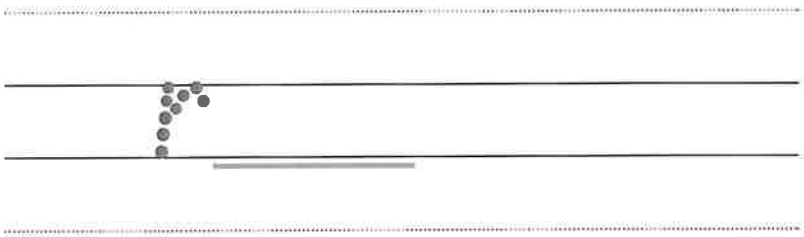

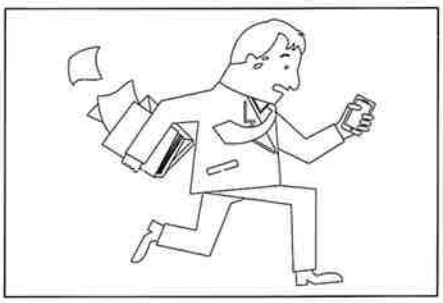

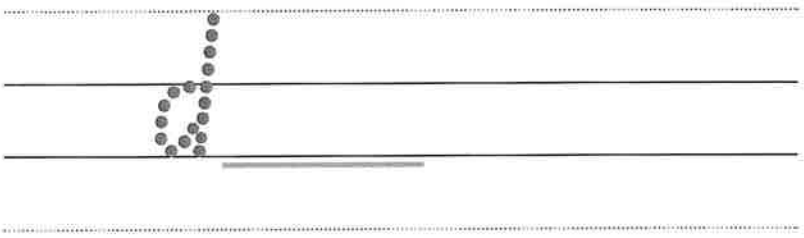

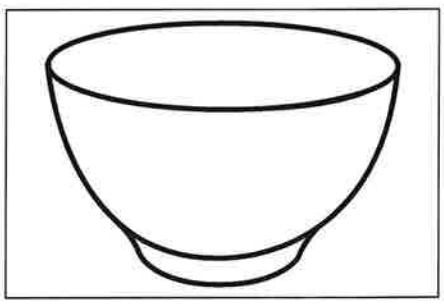

ish	ash	ush

© 2017 MultiLit Pty Ltd

MultiLit

Name: _____

Cut Paste and Trace

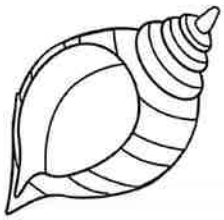 sh___	___sh 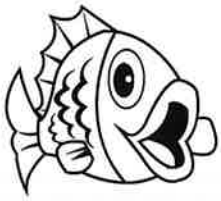

shell fish

© 2017 MultiLit Pty Ltd

MultiLit

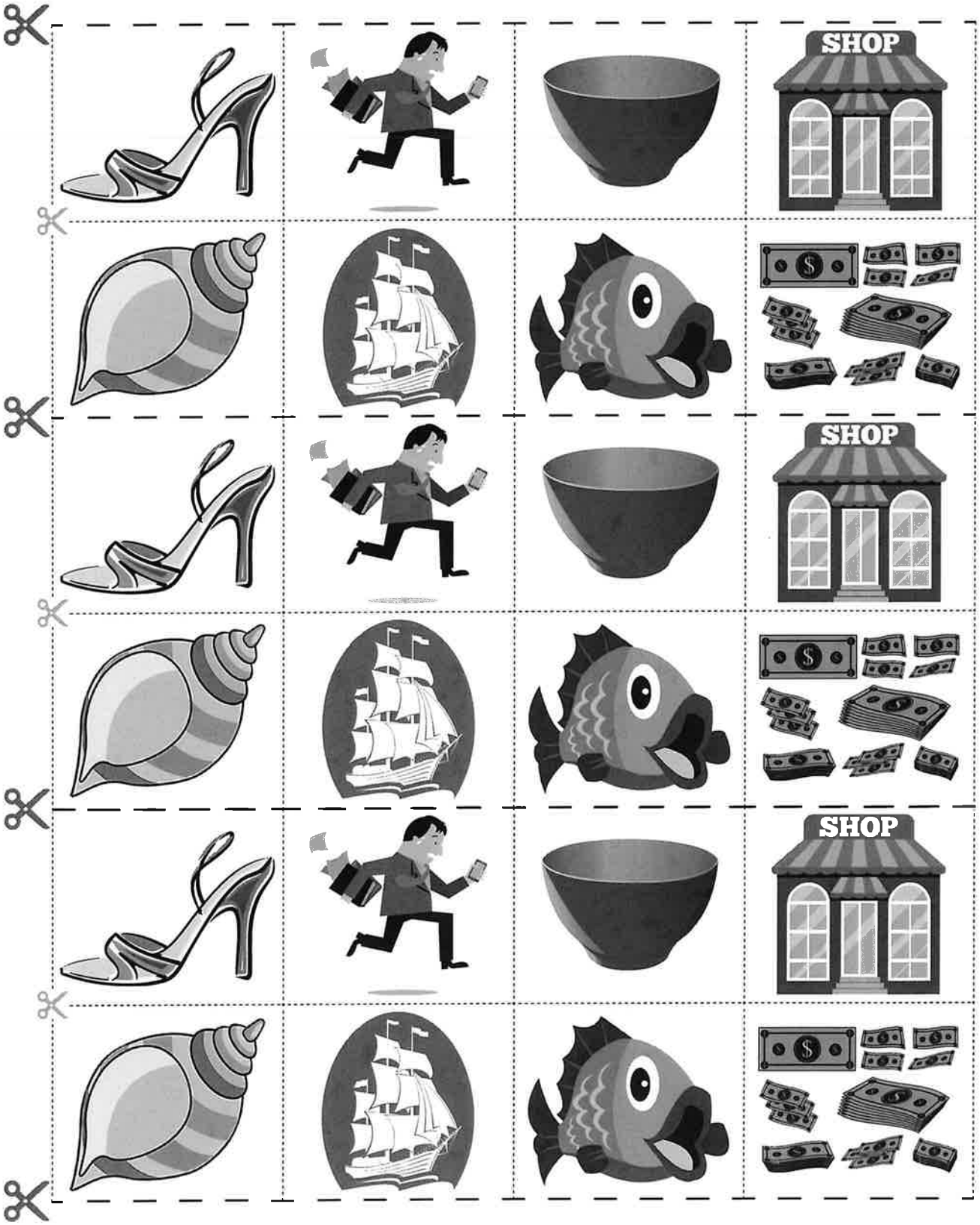

Picture sort – beginning and end sound /sh/

Materials: Glue, scissors, pencil, one set of pictures for each child
Instructions: Cut out pictures from Template. Glue pictures under beginning sound /sh/ or end sound /sh/. Trace the words on the last line. Read the words.

© 2017 MultiLit Pty Ltd

MultiLit

Complete the word

Name: _____

ll ss ff sh ck

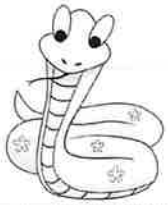	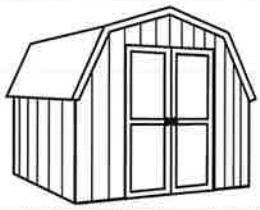	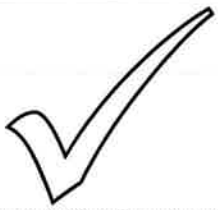
h i	l	i
n l	ed	n

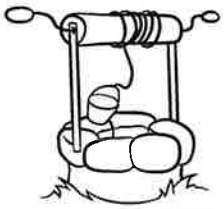	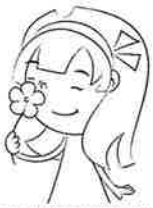	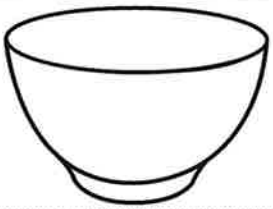
u s	s n	d i

Draw	Draw	Draw
f h	d k	b ll
fish	duck	bell

© 2017 MultiLit Pty Ltd

MultiLit

3-Dimensional Shapes

A 2-dimensional shape has height and width. A 3-dimensional shape has form and volume.

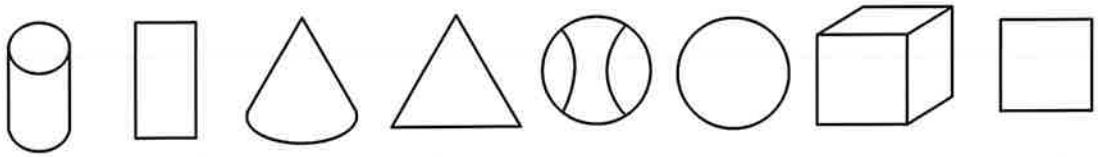

Can you tell the difference between the 2-dimensional and 3-dimensional shapes below?

cylinder rectangle cone triangle sphere circle cube square

2-Dimensional Shapes	3-Dimensional Shapes

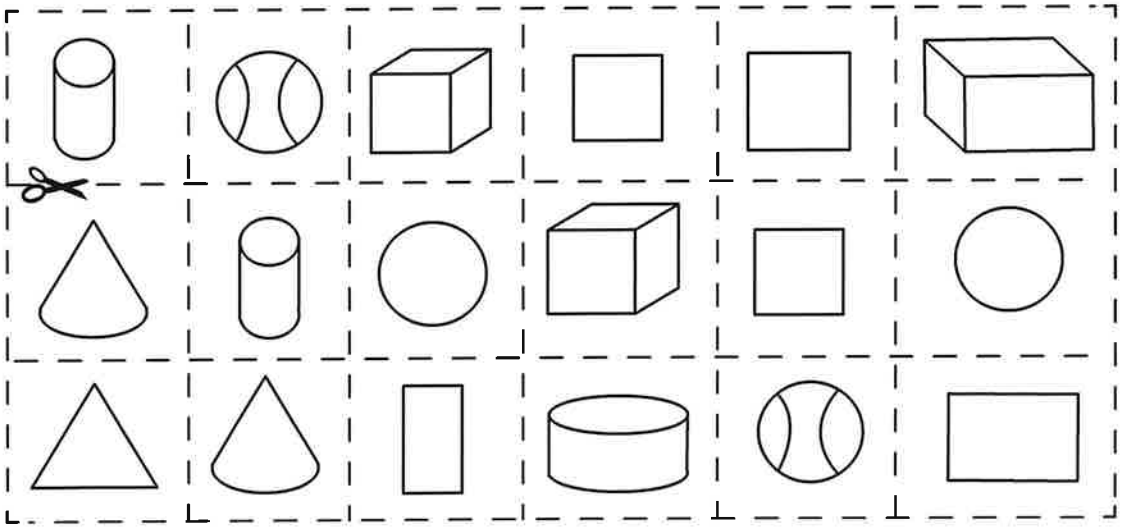

Identify the difference in the 2-D and 3-D shapes below by coloring them in, cutting them out and sorting them.

© 2007 - 2021 Education.com

Write the numbers that come before and after.

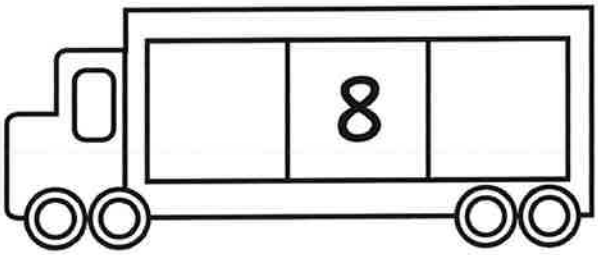

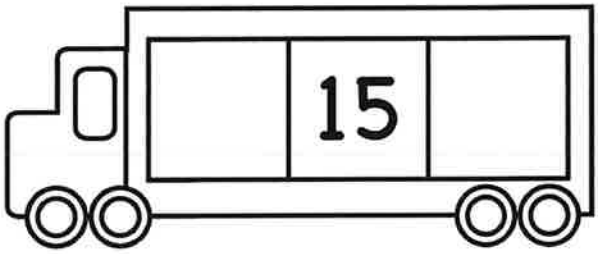

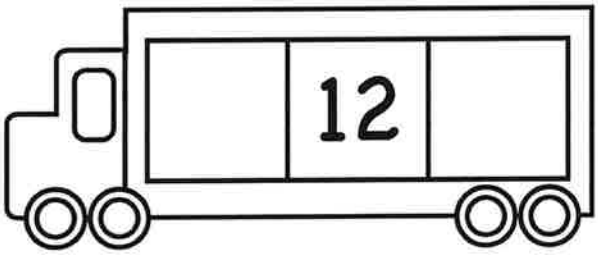

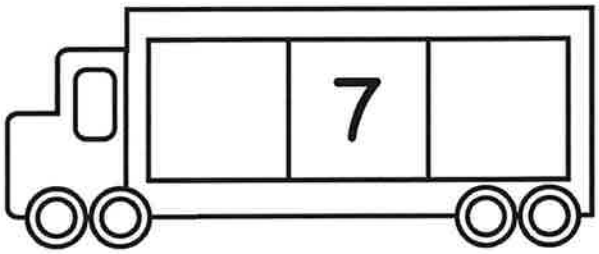

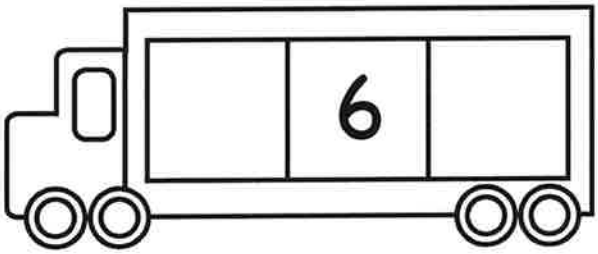

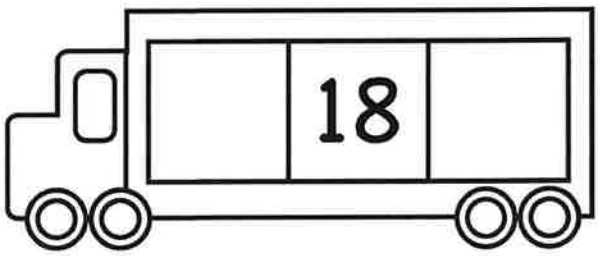

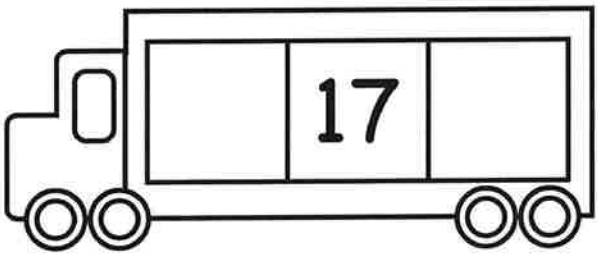

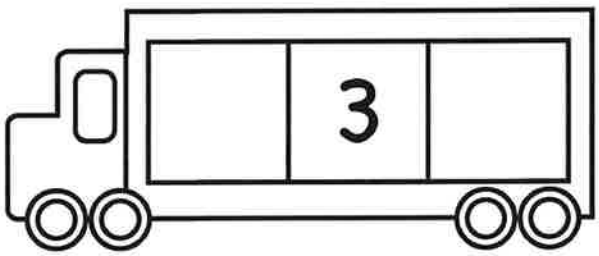

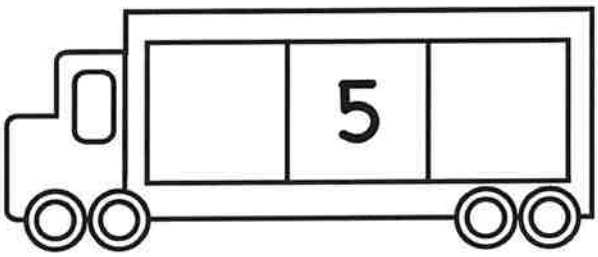

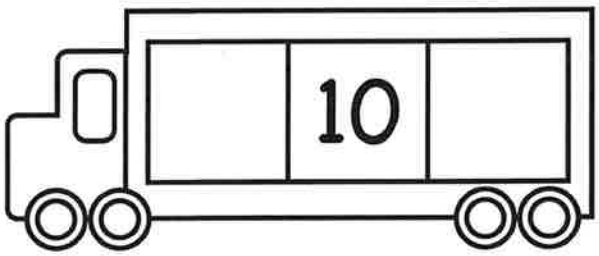

Copyright © 2015 www.worksheetfun.com All rights reserved

1 less	number	1 more
56	57	58
	24	
	65	
	38	
	46	

1 less	number	1 more
74	75	76
	91	
	16	
	29	
	62	

Copyright © 2016 www.worksheetfun.com All rights reserved

SUPERSTAR WORKSHEETS

Order by Length

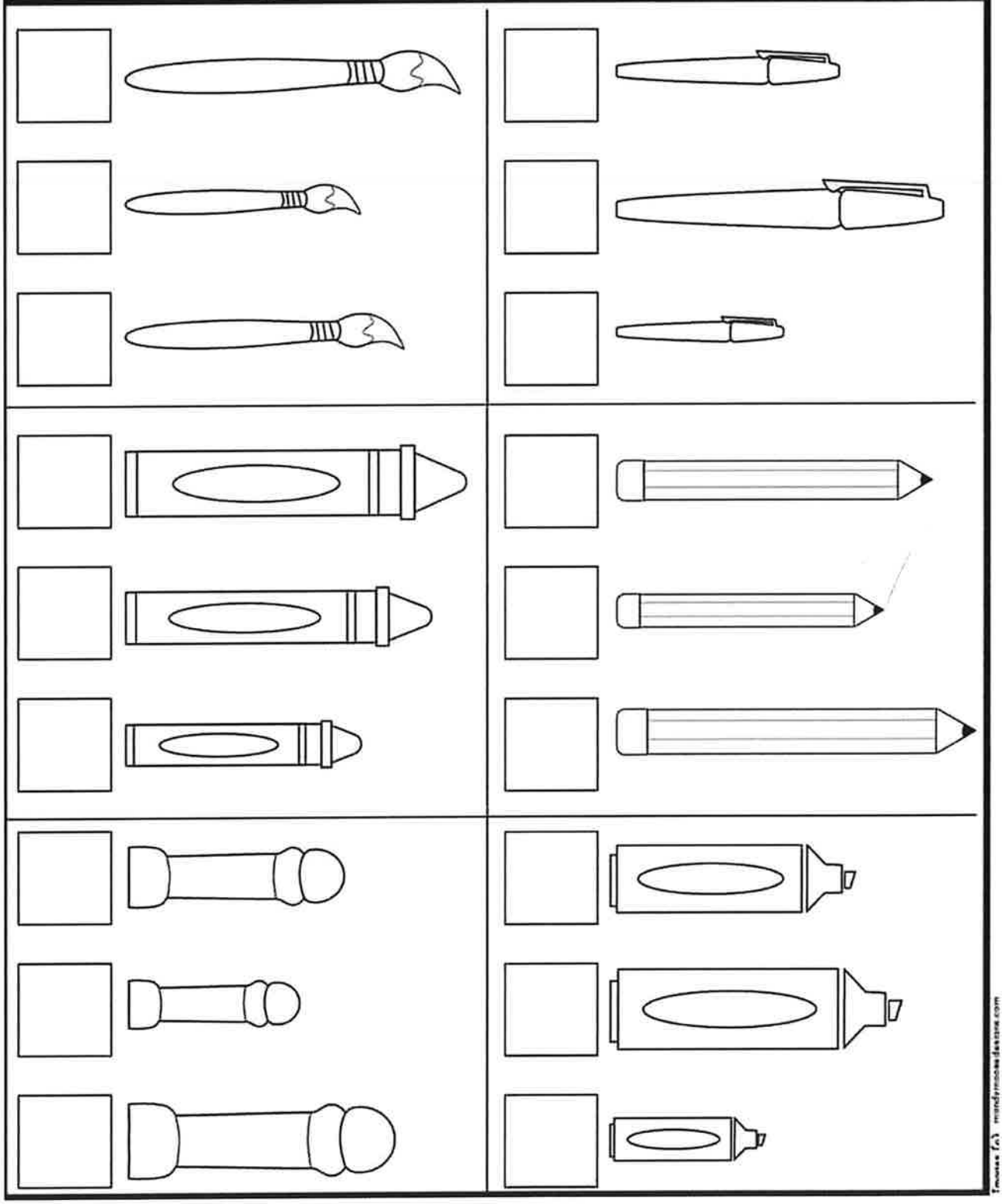

mandymoses.com

Length

Name: _____

1.

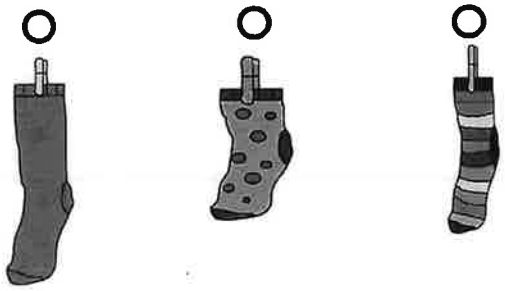

Which sock is the shortest?

2.

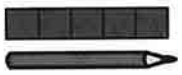

The pencil is the same length as ☐ blocks.

3.

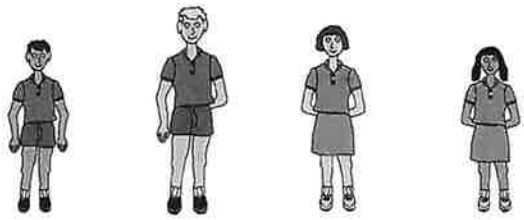

Who is the tallest?

4.

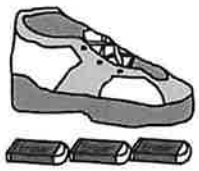

How long is the shoe?

- 1 eraser
- 3 erasers
- 2 erasers
- 4 erasers

5.

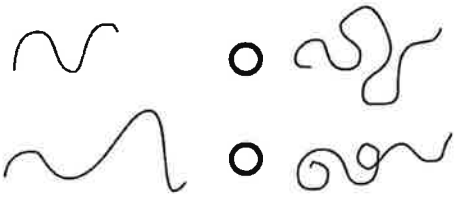

Which line is the shortest?

6.

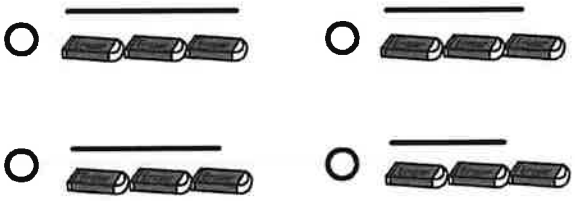

Which line is the longest?

7.

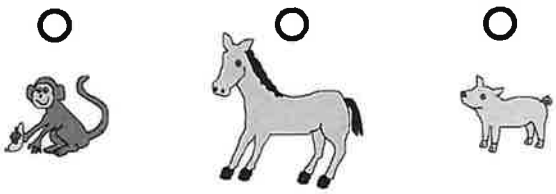

Which animal has the longest tail?

8.

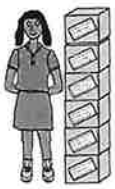

Sophie is as tall as _____

- 4 boxes
- 5 boxes
- 6 boxes

9.

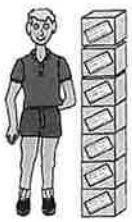

Daniel is as tall as ☐ boxes.

10. Daniel is ☐ box taller than Sophie.

score:

Copyright 2013 © Studyladder

Name: _____

qu

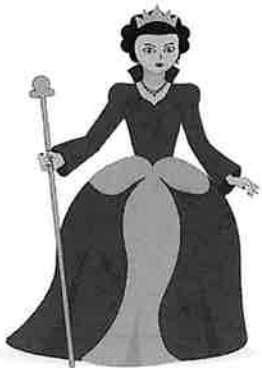

quiet queen

qu qu qu qu

qu qu qu qu

qu qu qu qu

Let's practise! 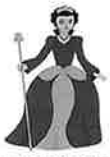 qu

© 2017 MultiLit Pty Ltd

Name: _____

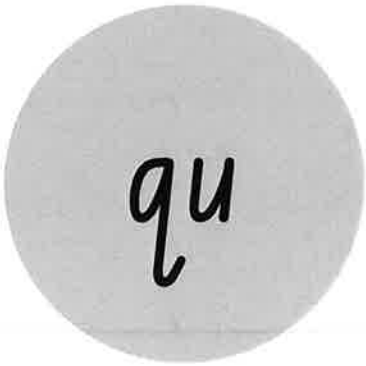

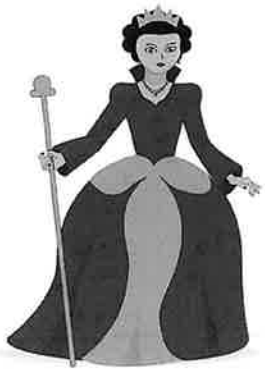

quiet queen

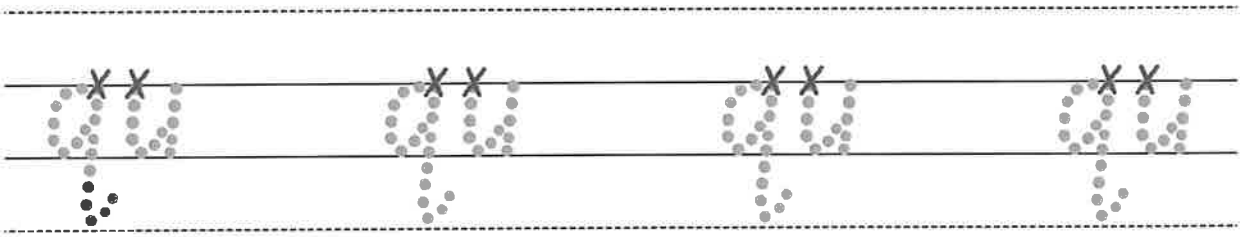

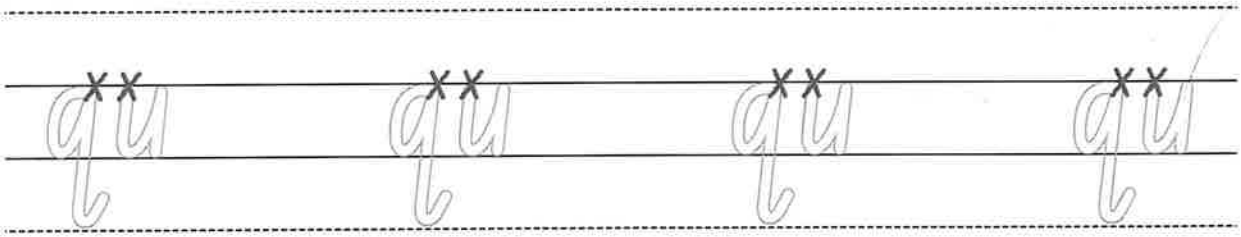

Let's practise! 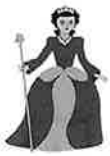 qu

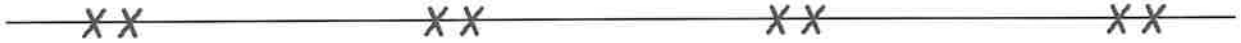

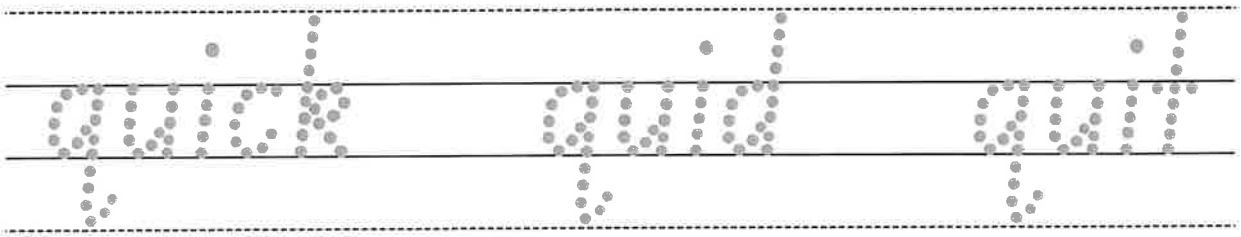

© 2017 MultiLit Pty Ltd

MultiLit

Name: _____ Date: _____

3-D Shapes in the World

Cut out the pictures and glue them next to the matching shape.

Rectangular Prism

Cube

Sphere

Cylinder

Triangular Pyramid

Cone

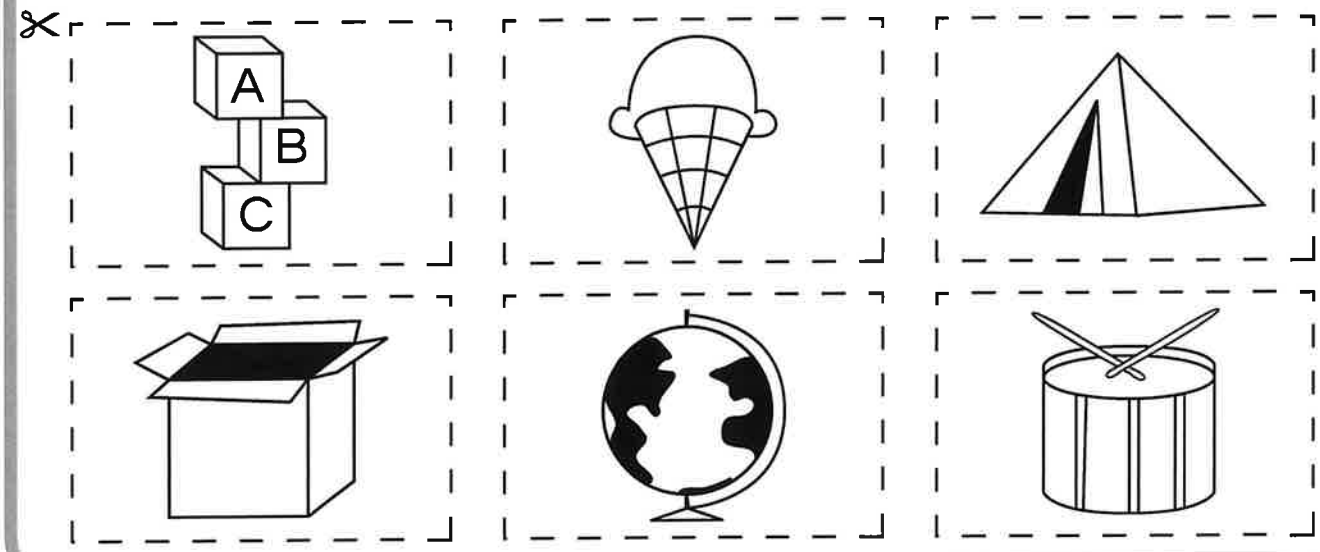

© 2007 - 2021 Education.com

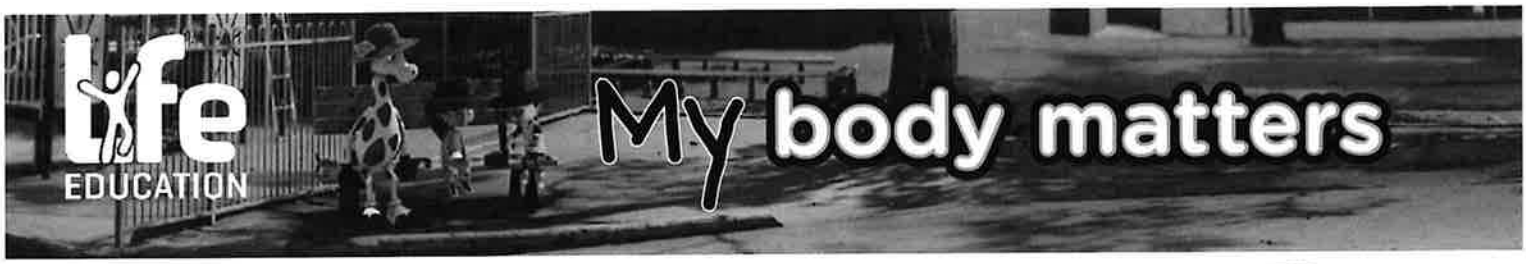

Eat

Your food day

Keep a record of the food you have eaten today.

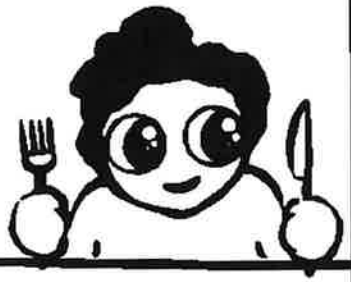	EVERYDAY FOOD	SOMETIMES FOOD
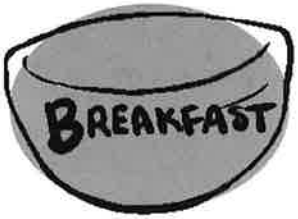		
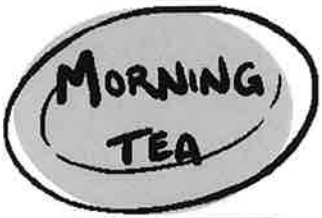		
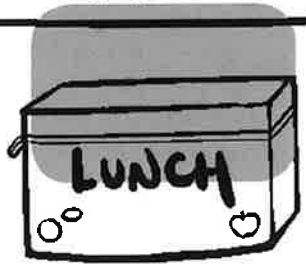		
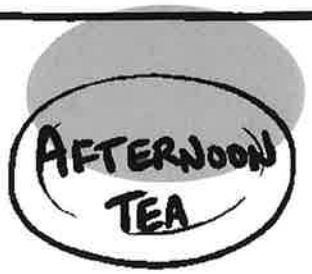		

Proudly supported by Fresh Food Kids

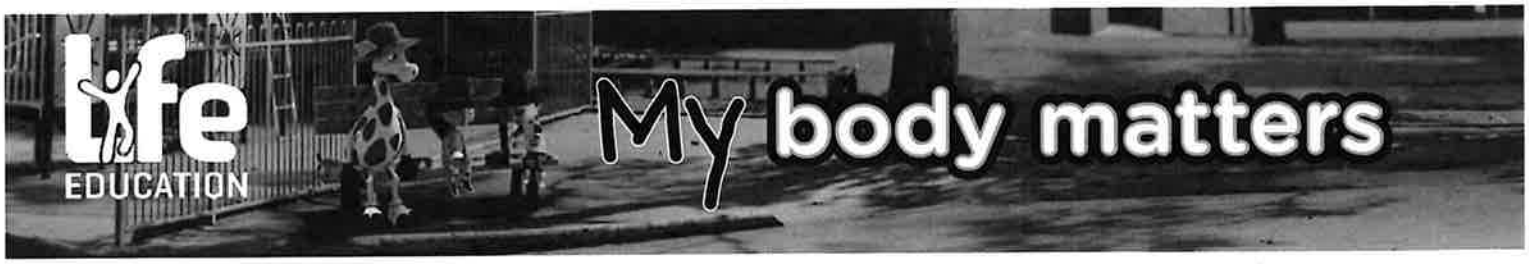

Your fitness routine

Move

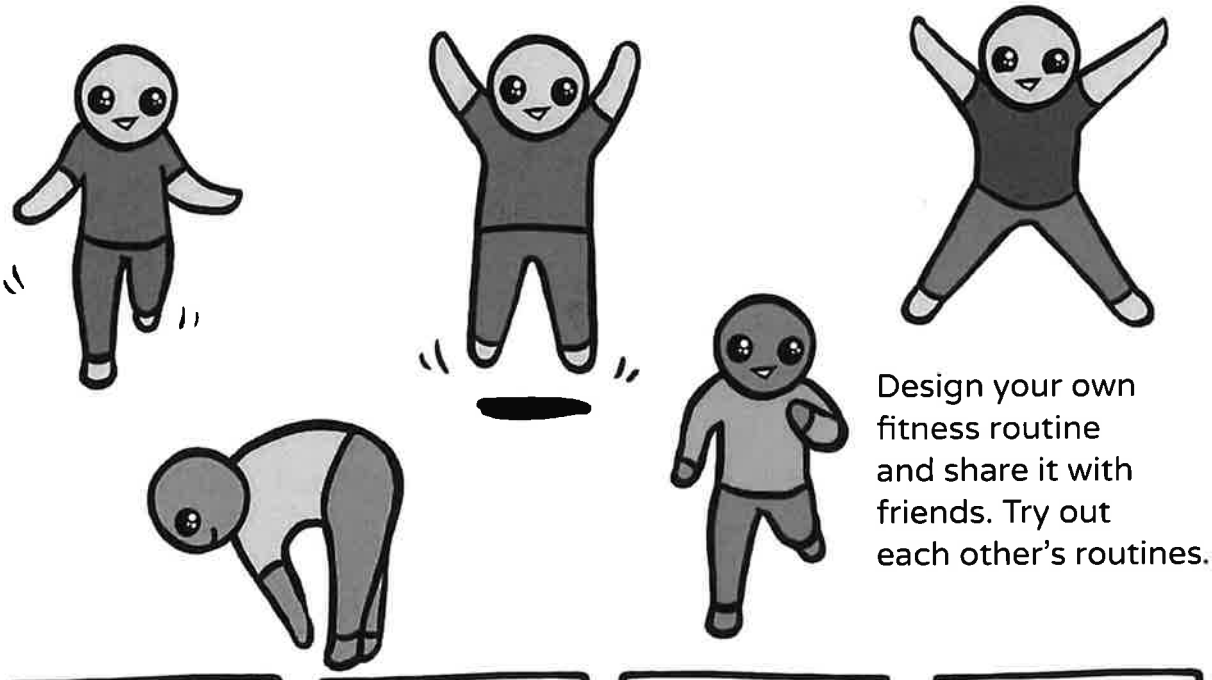

Draw your routine into these boxes and try it out.

Design your own fitness routine and share it with friends. Try out each other's routines.

Proudly supported by Fresh Food Kids

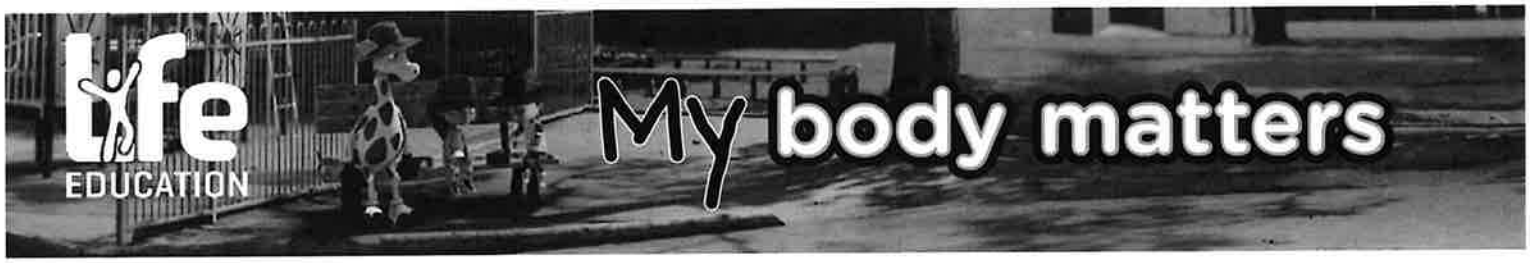

The Healthy Body Dice game

Play

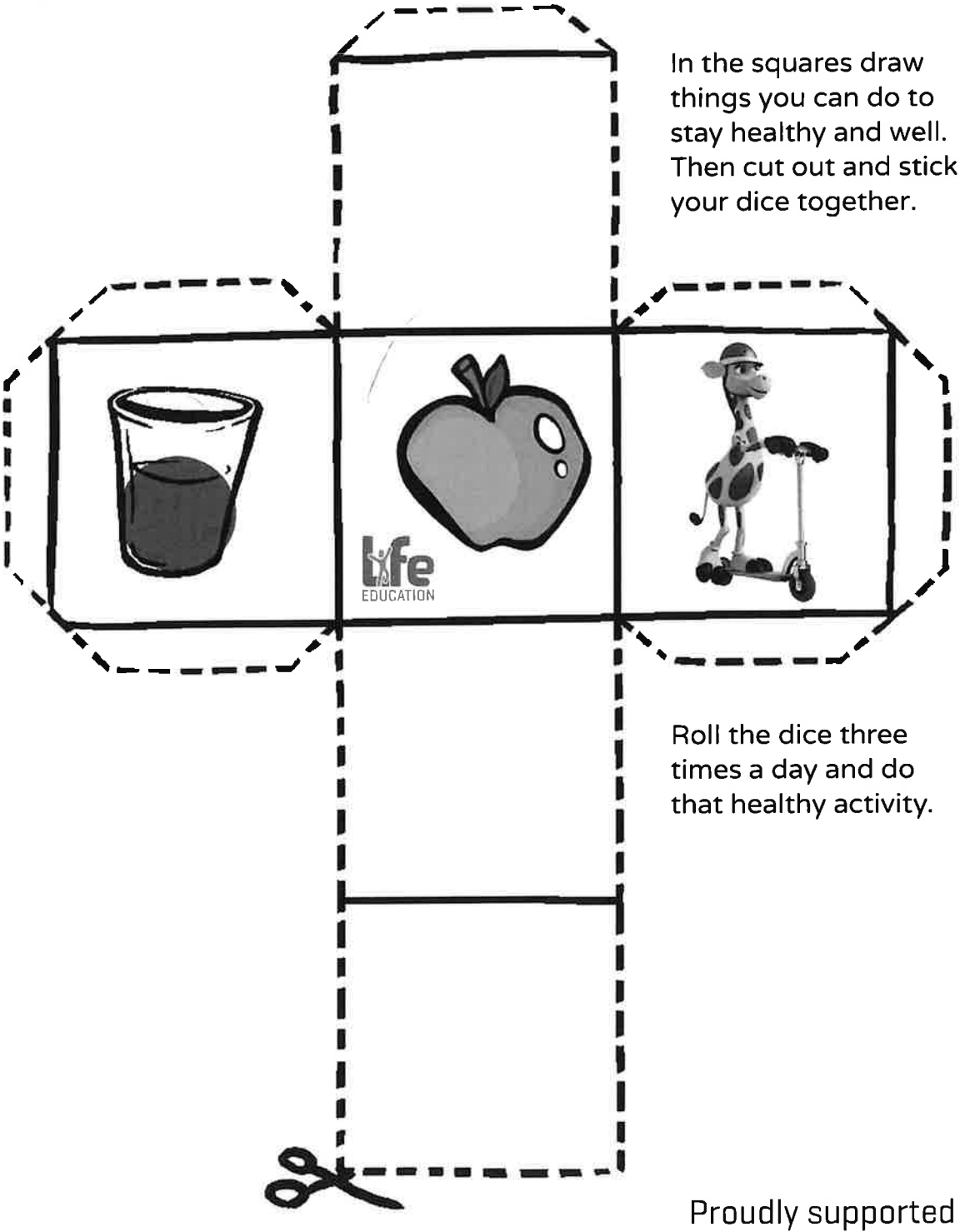

In the squares draw things you can do to stay healthy and well. Then cut out and stick your dice together.

Roll the dice three times a day and do that healthy activity.

Proudly supported by Fresh Food Kids

Name: _____

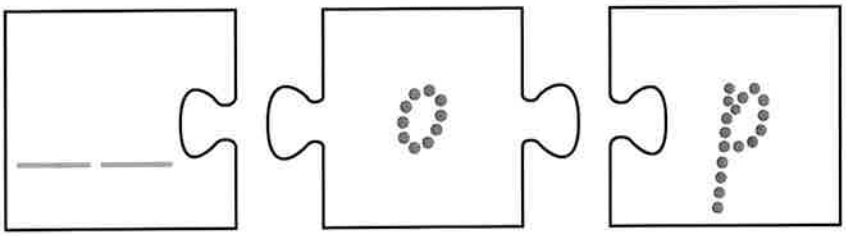

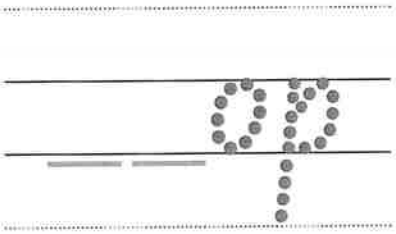

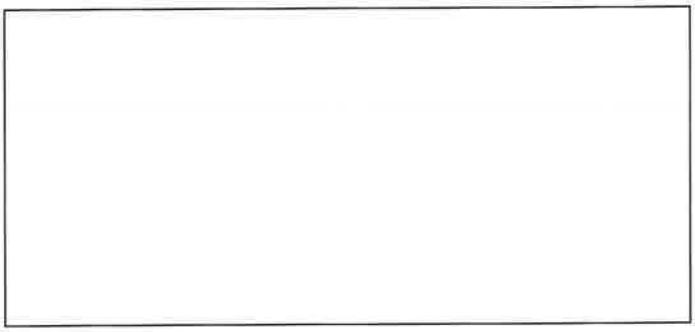

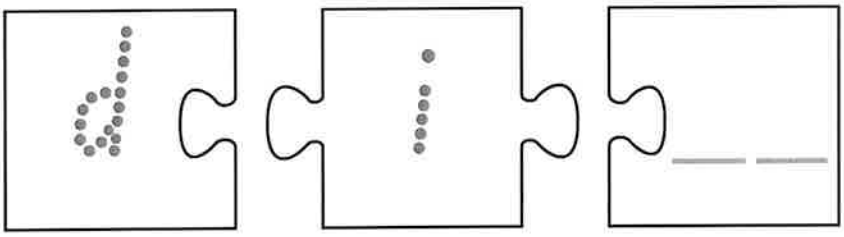

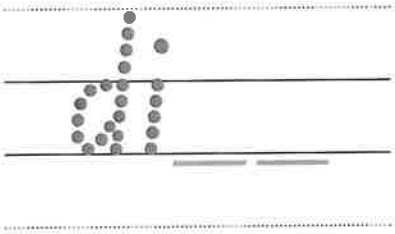

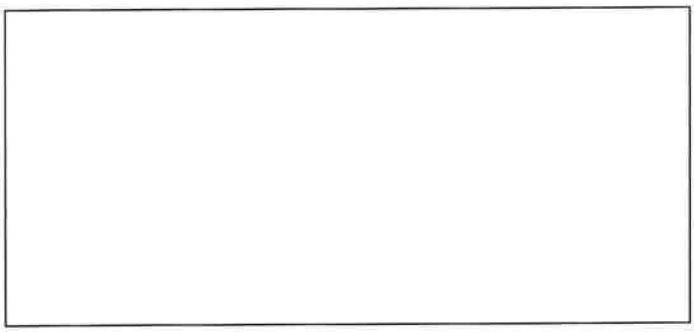

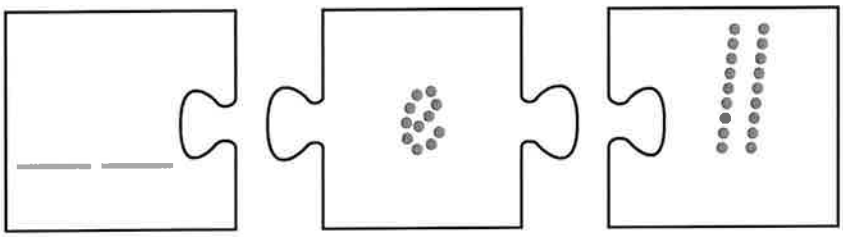

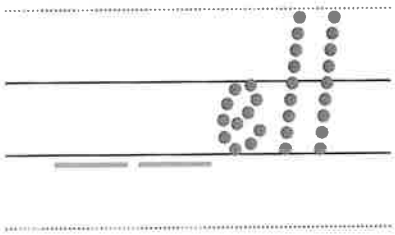

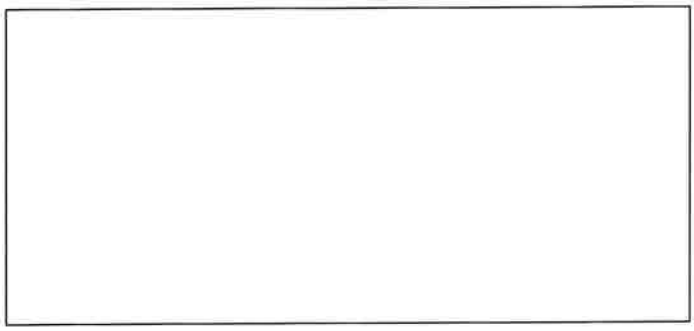

© 2017 MultiLit Pty Ltd

MultiLit

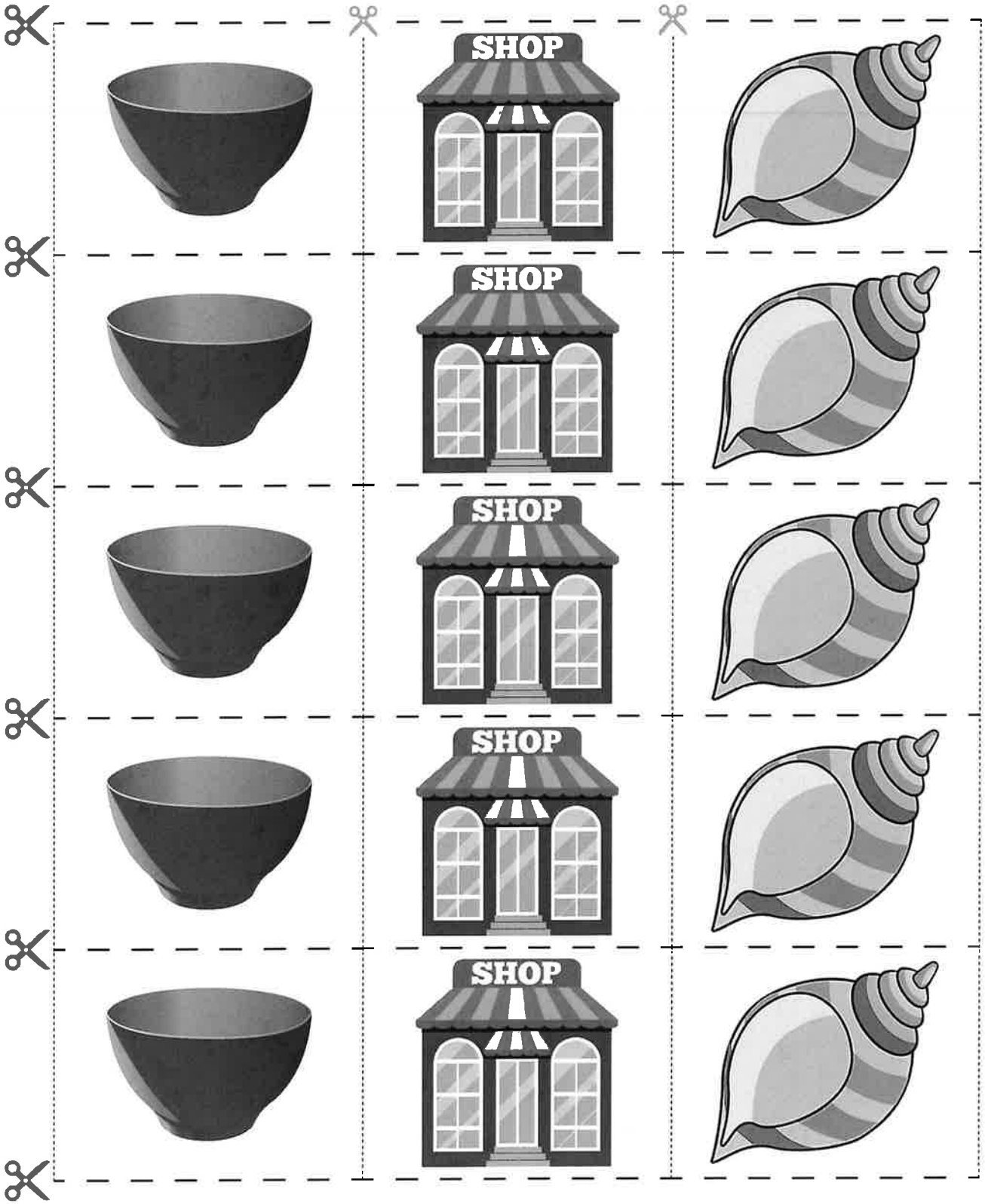

Materials: Pencil, scissors, glue, one set of pictures for each child
Instructions: Cut out the pictures from the Template. Fill in the spaces in the puzzle pieces with 'sh'. Trace the rest of the word. Match the pictures to the correct word and glue onto the sheet.

© 2017 MultiLit Pty Ltd

Name: _____

Cut Paste and Trace

all	call	ball	tall	little

All the men are big and tall.

A little ball fell off the wall.

Draw

© 2017 MultiLit Pty Ltd

MultiLit

Materials: Pencil, coloured pencils, scissors, glue
Instructions: Cut out the words from the Template. Match the words to the correct Tricky Word in the top row and glue in place. Read the words. Trace and read the sentences and draw a picture to illustrate.

all	call	ball	tall	little
all	call	ball	tall	little
all	call	ball	tall	little
all	call	ball	tall	little
all	call	ball	tall	little
all	call	ball	tall	little

© 2017 MultiLit Pty Ltd

is	Wizzil	very
a	witch.	bored

Making 10

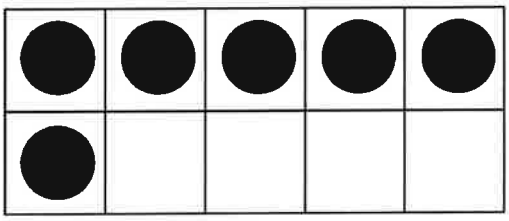

6 + ☐ = 10

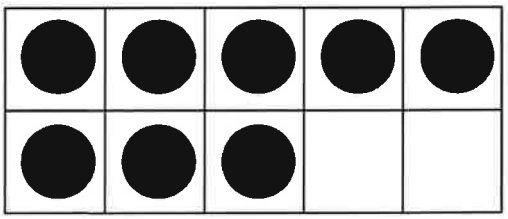

8 + ☐ = 10

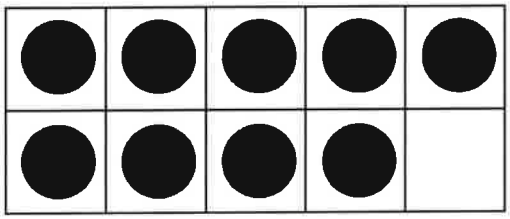

9 + ☐ = 10

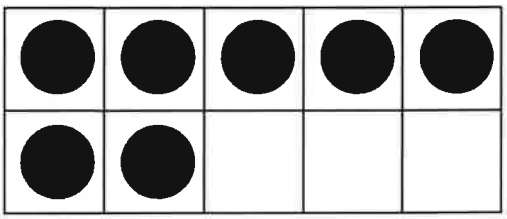

7 + ☐ = 10

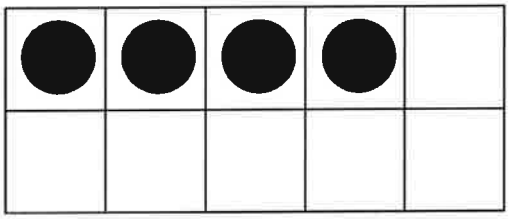

4 + ☐ = 10

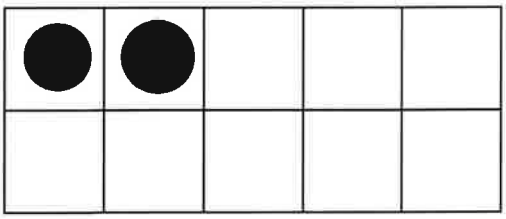

2 + ☐ = 10

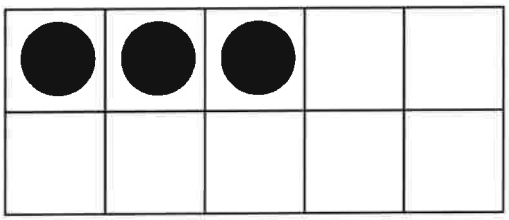

3 + ☐ = 10

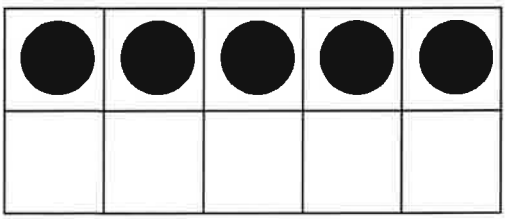

5 + ☐ = 10

Copyright © 2015 www.worksheetfun.com All rights reserved

RAINBOW to 10

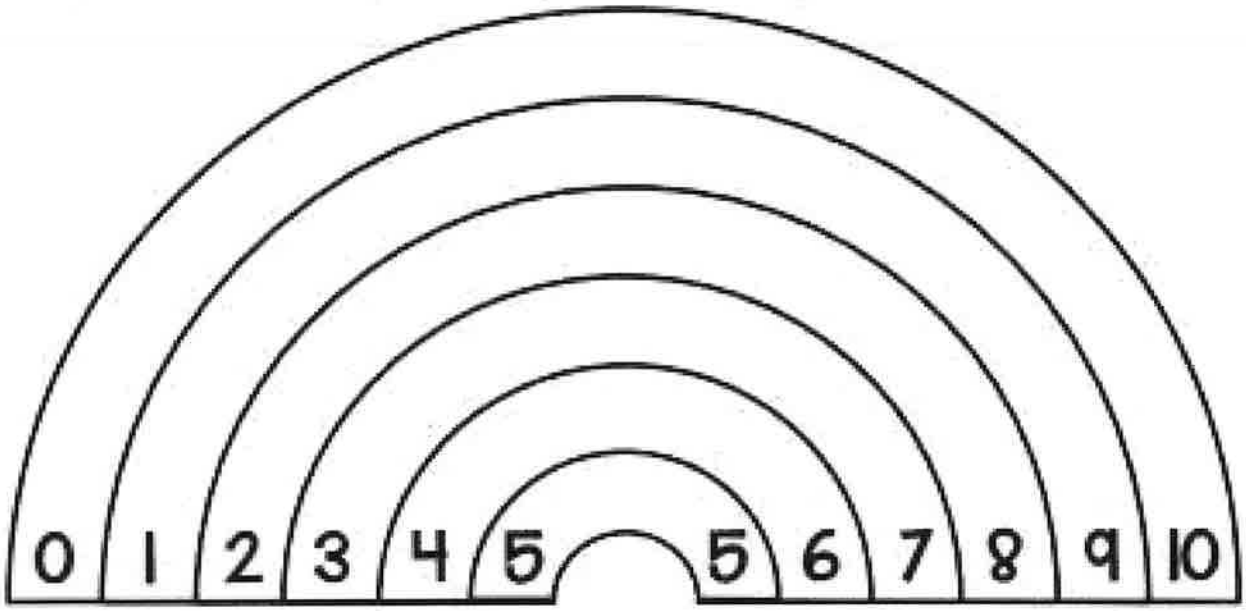

How many ways can you make 10?

___ + ___ = 10	___ + ___ = 10
___ + ___ = 10	___ + ___ = 10
___ + ___ = 10	___ + ___ = 10
___ + ___ = 10	___ + ___ = 10
___ + ___ = 10	___ + ___ = 10
___ + ___ = 10	___ + ___ = 10

© Cupcake 2010

8	9		11	
10		12		14
32	33		35	
29			32	
44		46		48
15	16			19

19		17	16	
35	34			
13	12			9
14	13		11	
27	26			23
12		10	9	

Lesson 86 – Handwriting 26a
Digraph 'ee'

Name: _____

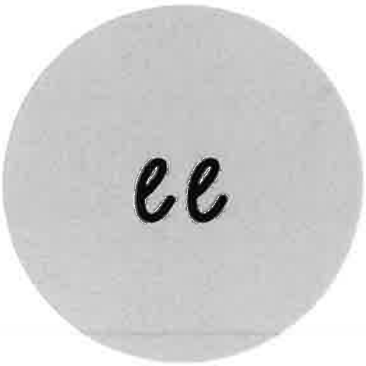

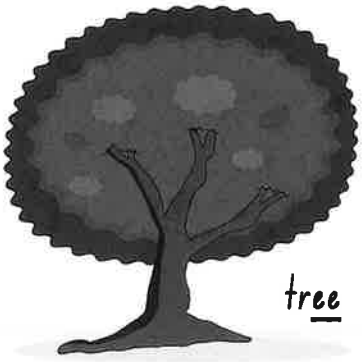

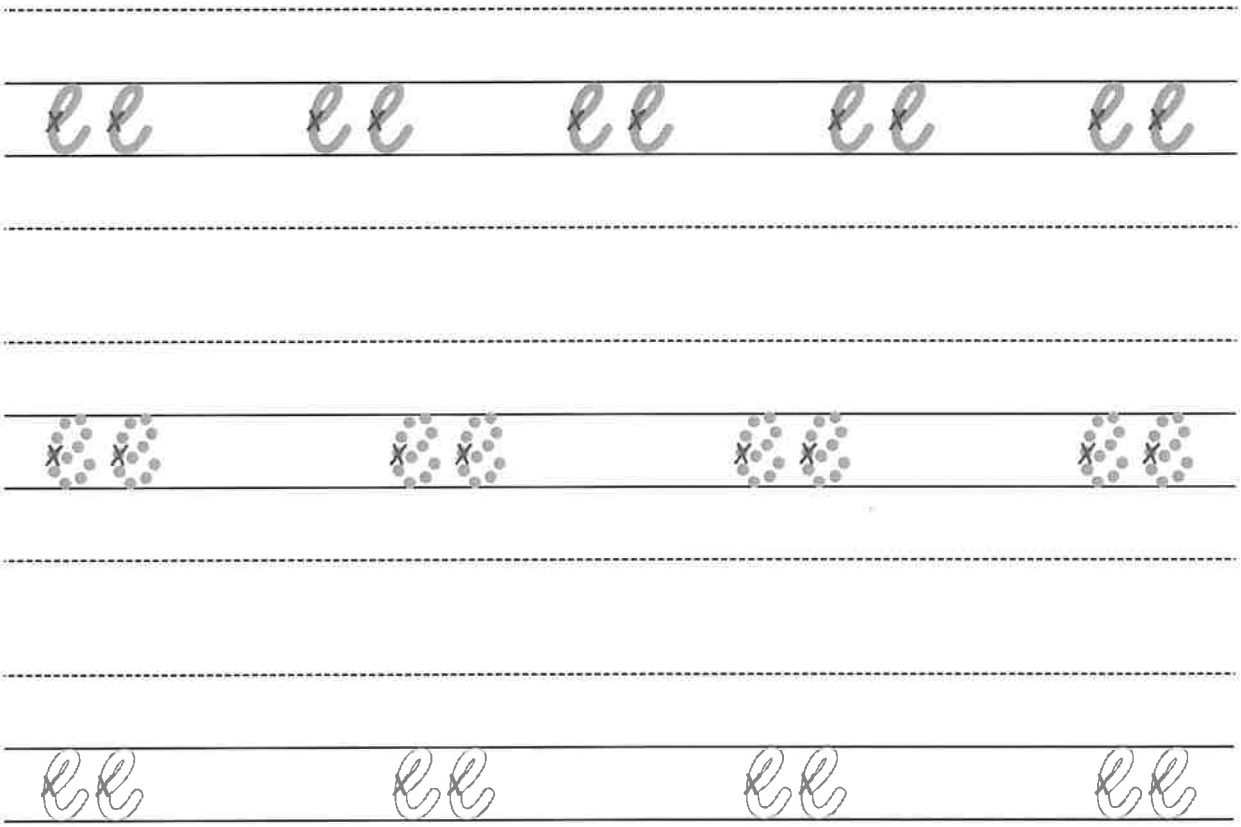

Let's practise! 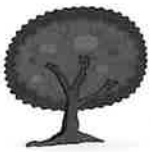 ee

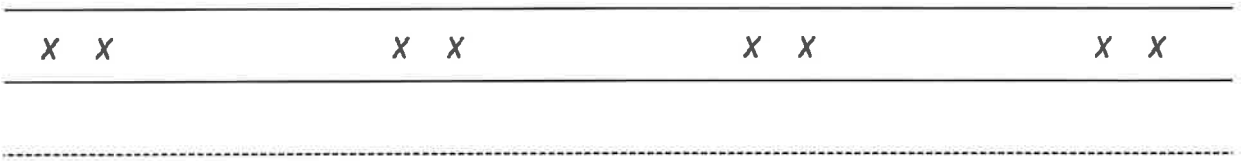

© 2017 MultiLit Pty Ltd

MultiLit

Lesson 86 – Handwriting 26b
Digraph 'ee'

Name: _____

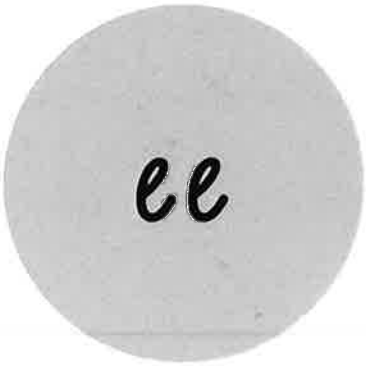

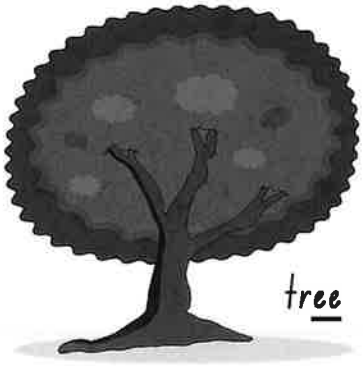

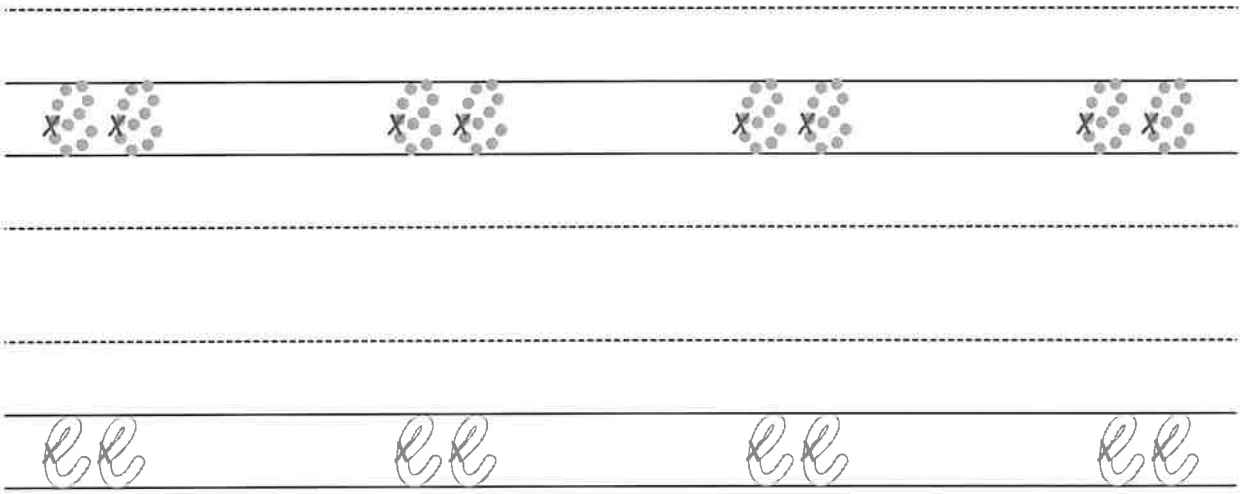

Let's practise! 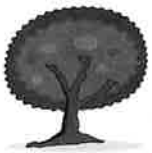 ee

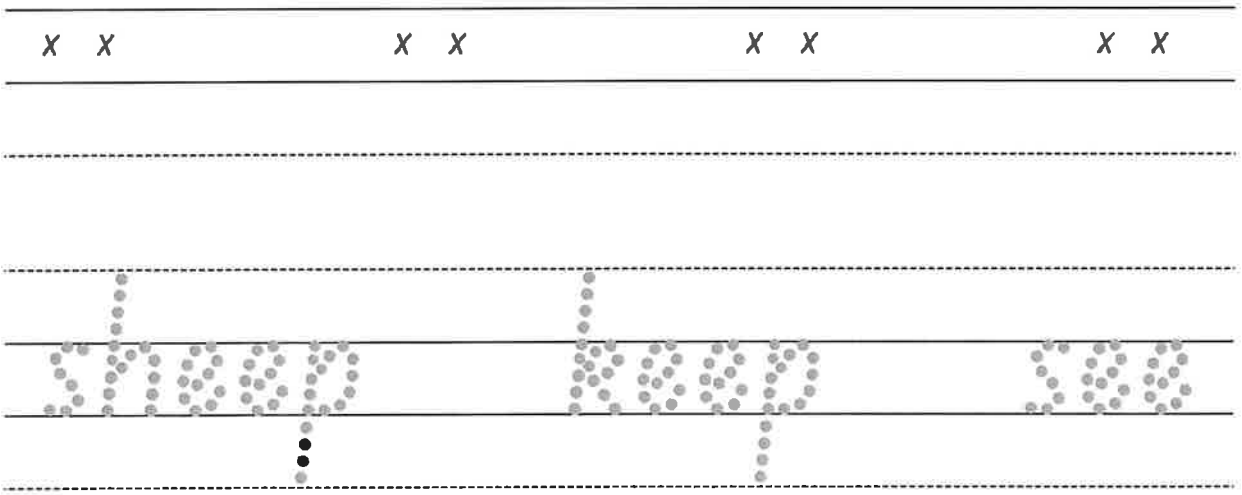

© 2017 MultiLit Pty Ltd

MultiLit

SUPERSTAR WORKSHEETS

Addition Doubles

NAME:

5 + 5 = ◯	1 + 1 = ◯
7 + 7 = ◯	0 + 0 = ◯
6 + 6 = ◯	3 + 3 = ◯
4 + 4 = ◯	8 + 8 = ◯
3 + 3 = ◯	9 + 9 = ◯
2 + 2 = ◯	5 + 5 = ◯
9 + 9 = ◯	4 + 4 = ◯

SUPERSTAR WORKSHEETS

Addition Doubles +1

NAME:

6 + 6 = ☐	so	6 + 7 = ☐
2 + 2 = ☐	so	2 + 3 = ☐
4 + 4 = ☐	so	4 + 5 = ☐
10 + 10 = ☐	so	10 + 11 = ☐
7 + 7 = ☐	so	7 + 8 = ☐
9 + 9 = ☐	so	9 + 10 = ☐
3 + 3 = ☐	so	3 + 4 = ☐

Subtraction

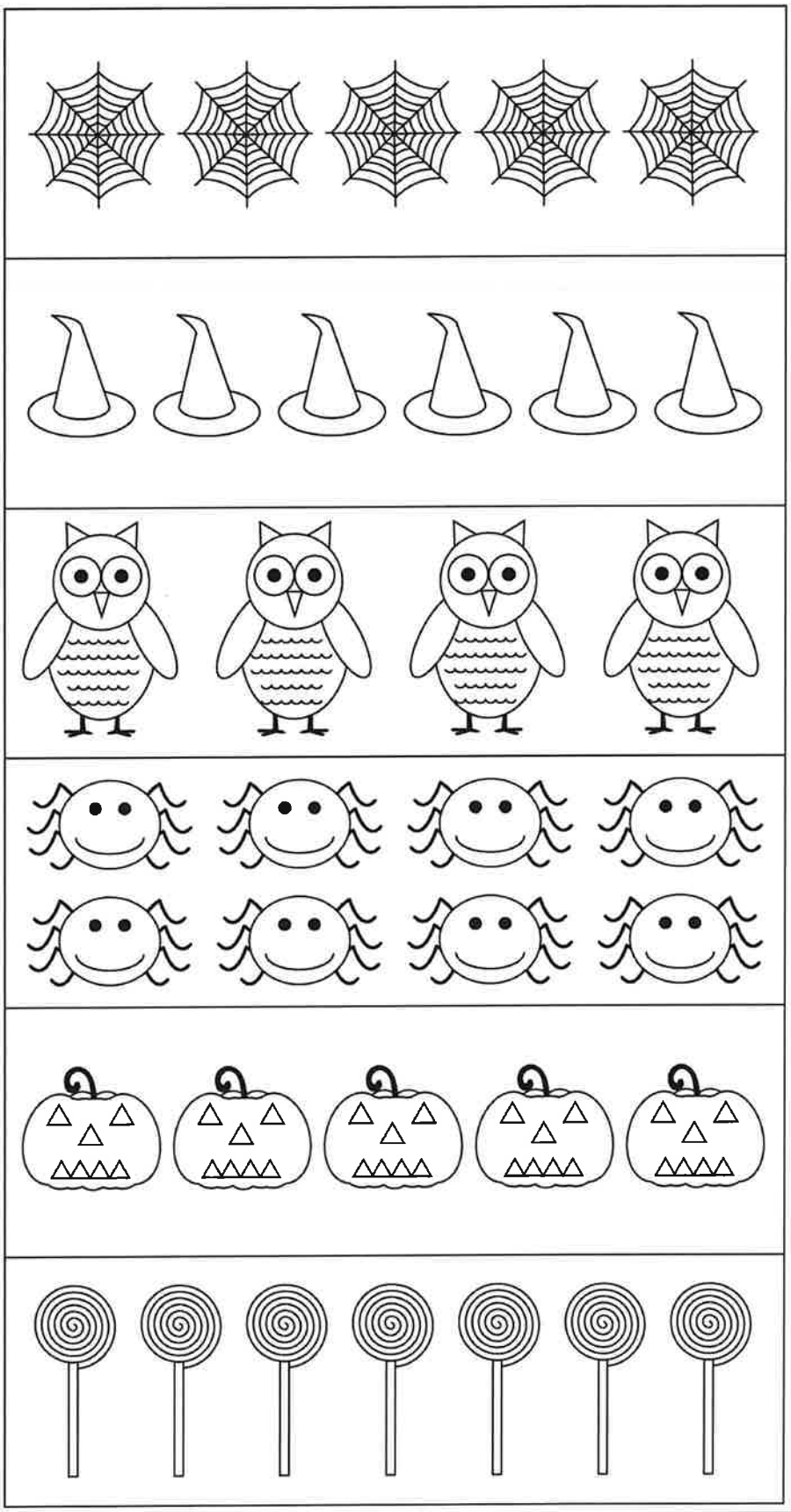

5 - 3 = ☐

6 - 2 = ☐

4 - 1 = ☐

8 - 3 = ☐

5 - 2 = ☐

7 - 3 = ☐

Copyright © 2019 www.worksheetfun.com All rights reserved

SUPERSTAR WORKSHEETS

Subtraction

NAME:

5 - 2 = ◯	5 - 5 = ◯
6 - 4 = ◯	4 - 1 = ◯
10 - 2 = ◯	7 - 2 = ◯
9 - 5 = ◯	6 - 4 = ◯
5 - 4 = ◯	9 - 2 = ◯
8 - 1 = ◯	10 - 3 = ◯
9 - 0 = ◯	2 - 1 = ◯