Name: _____

Place Value

Count the blocks and write how many tens/ones there are.

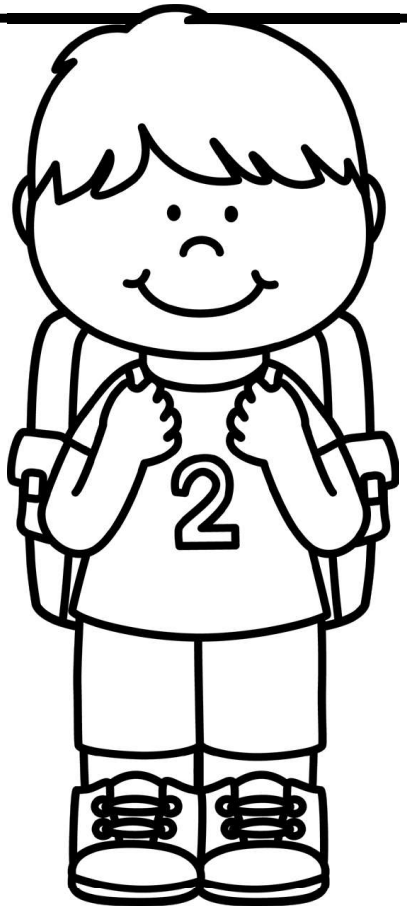

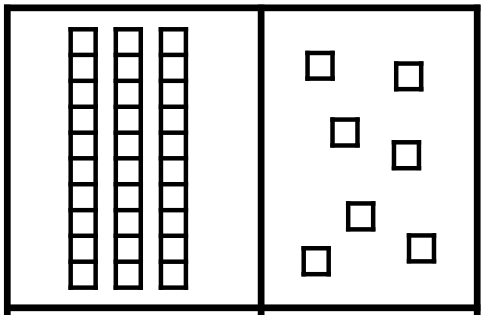

tens	ones

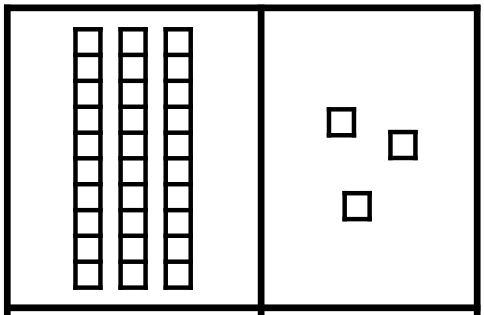

tens	ones

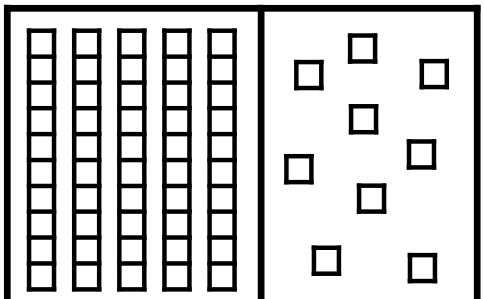

tens	ones

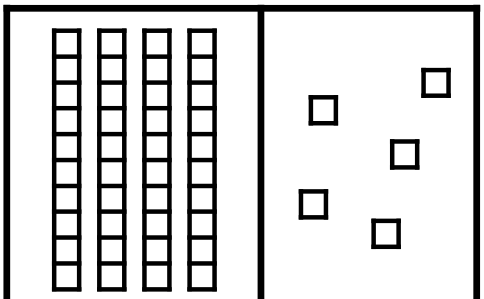

tens	ones

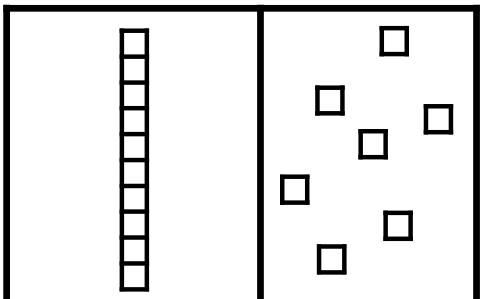

tens	ones

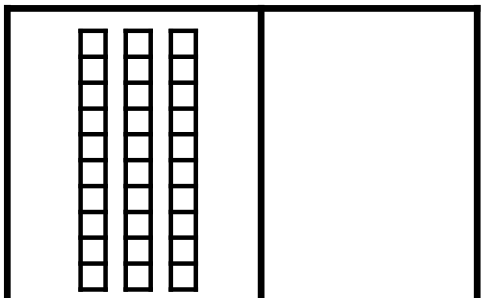

tens	ones

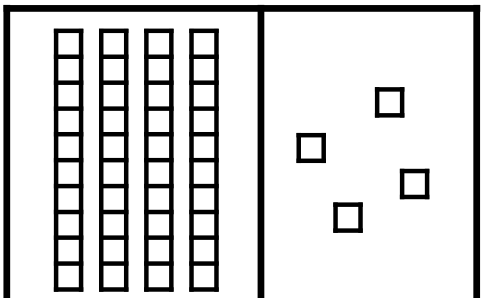

tens	ones

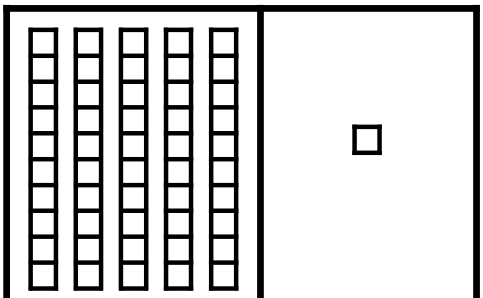

tens	ones

© My Teaching Pal